Bangladesh University of Engineering and Technology

Department of Mechanical Engineering

Assignment-1

ME 260 – SOLIDWORKS

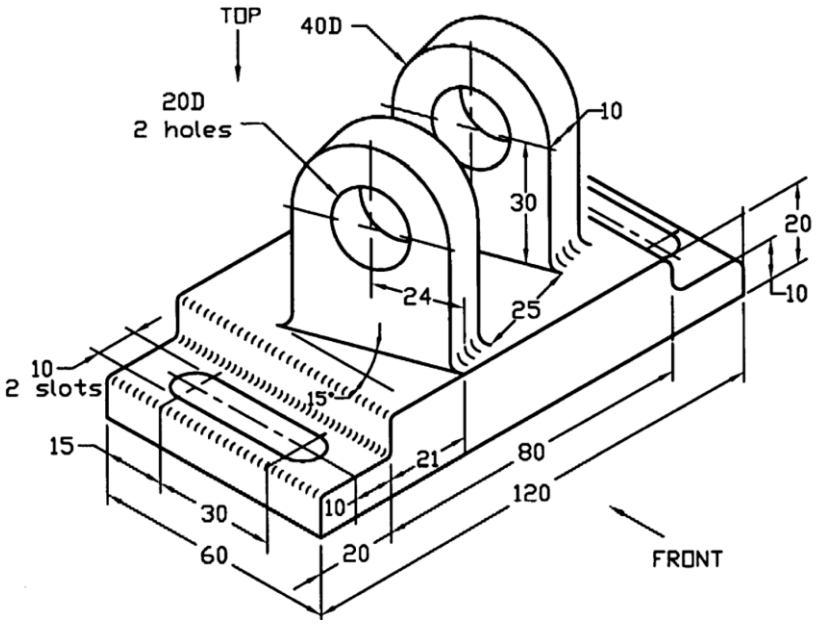

♣ **Draw the isometric view of the pin support as shown below**.
Put the top, front and LS View on a drawing sheet.

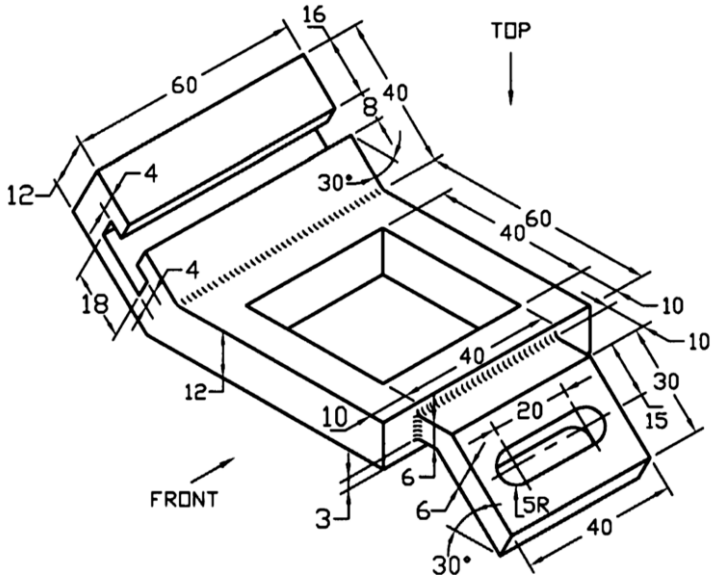

♣ **Draw the isometric view of the guide bracket as shown below**.
Put the top, front and RS View on a drawing sheet.

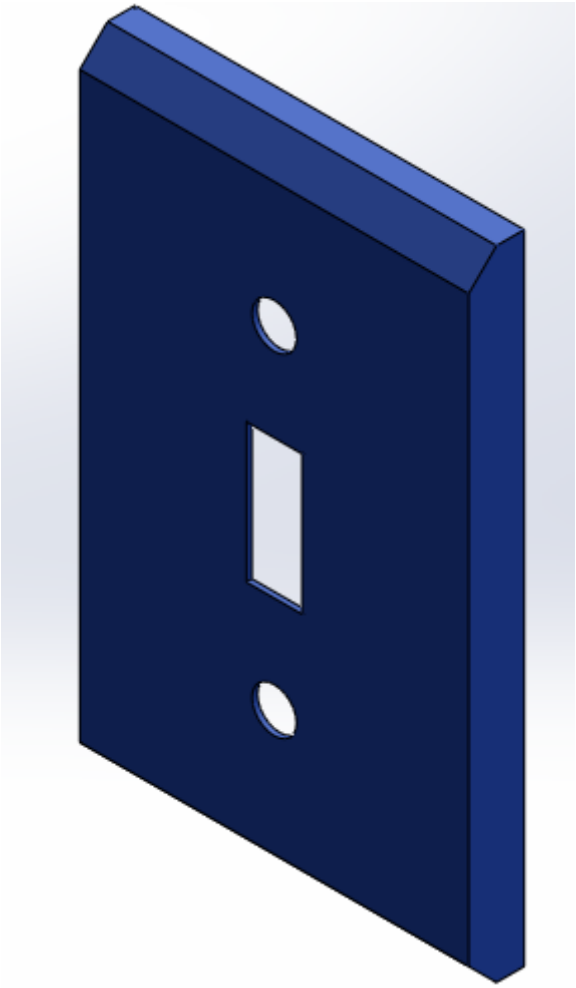

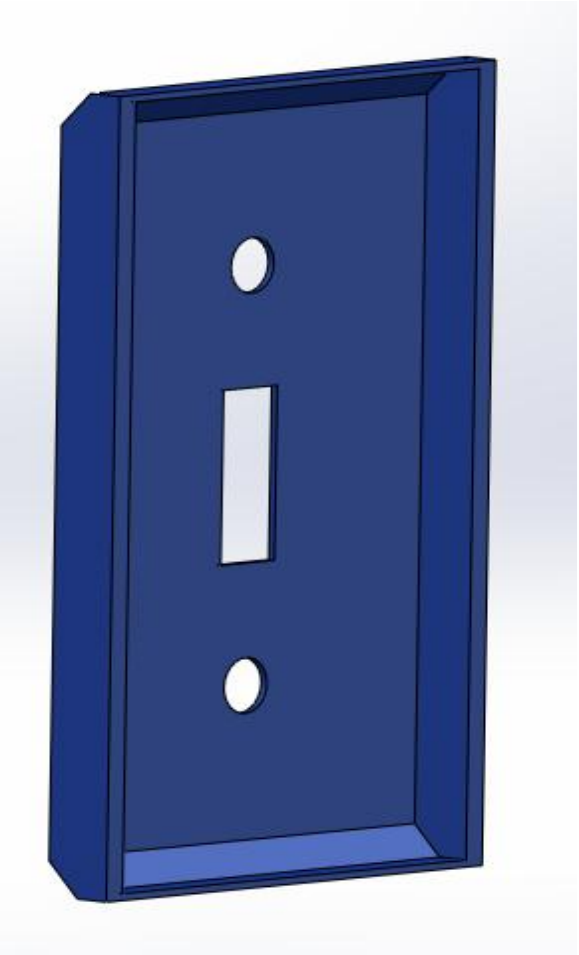

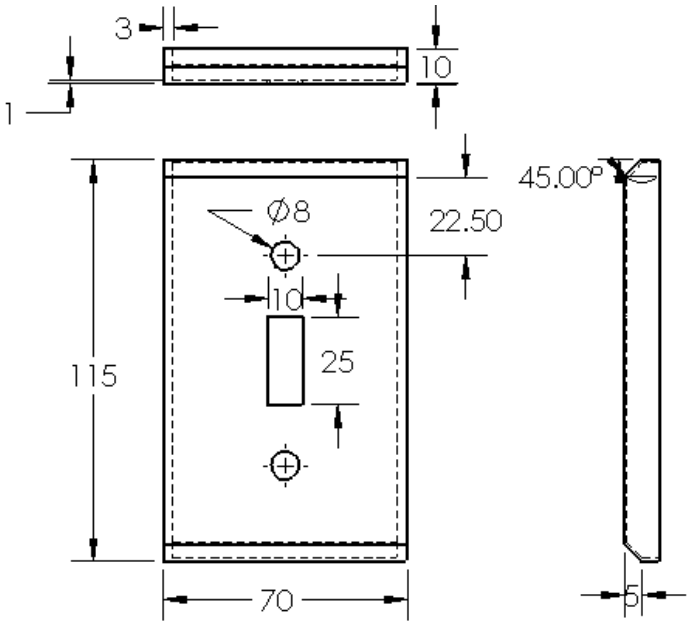

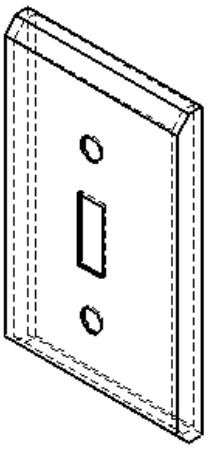

♣ **Draw the isometric view of the switch plate as shown below**.

Put the top, front and RS View on a drawing sheet.